NAME:……

DATE:……

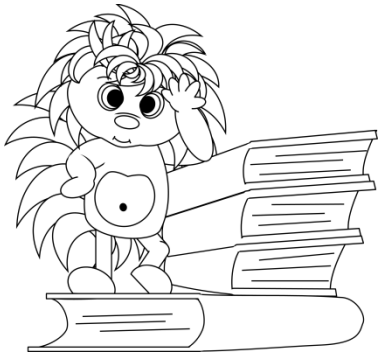

Find the sum using the number line.

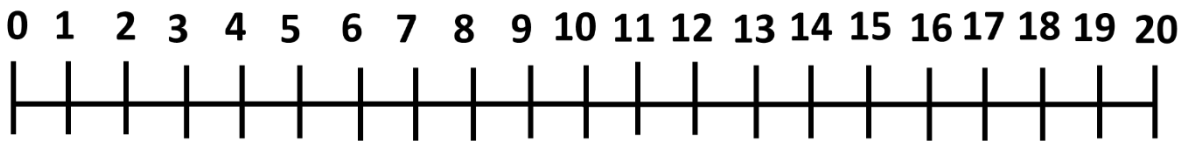

4 + 7 = ☐

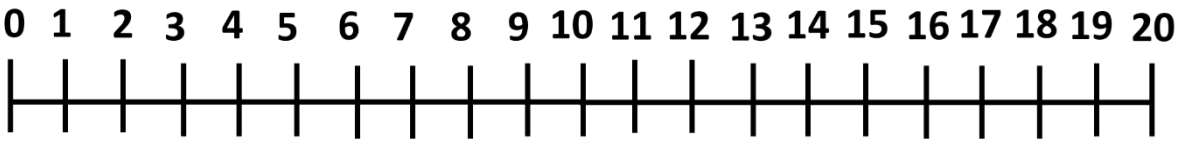

5 + 8 = ☐

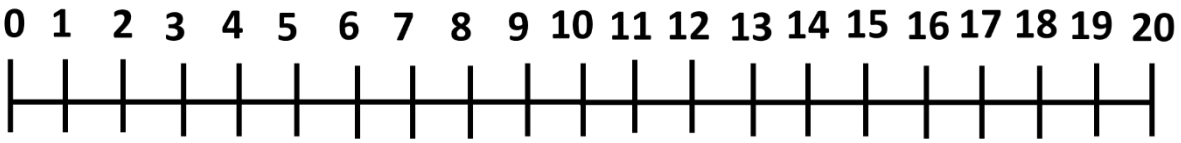

9 + 9 = ☐

http://teachers-make.com