FIȘĂ DE LUCRU – Matematică

NUME:……

DATA:…….

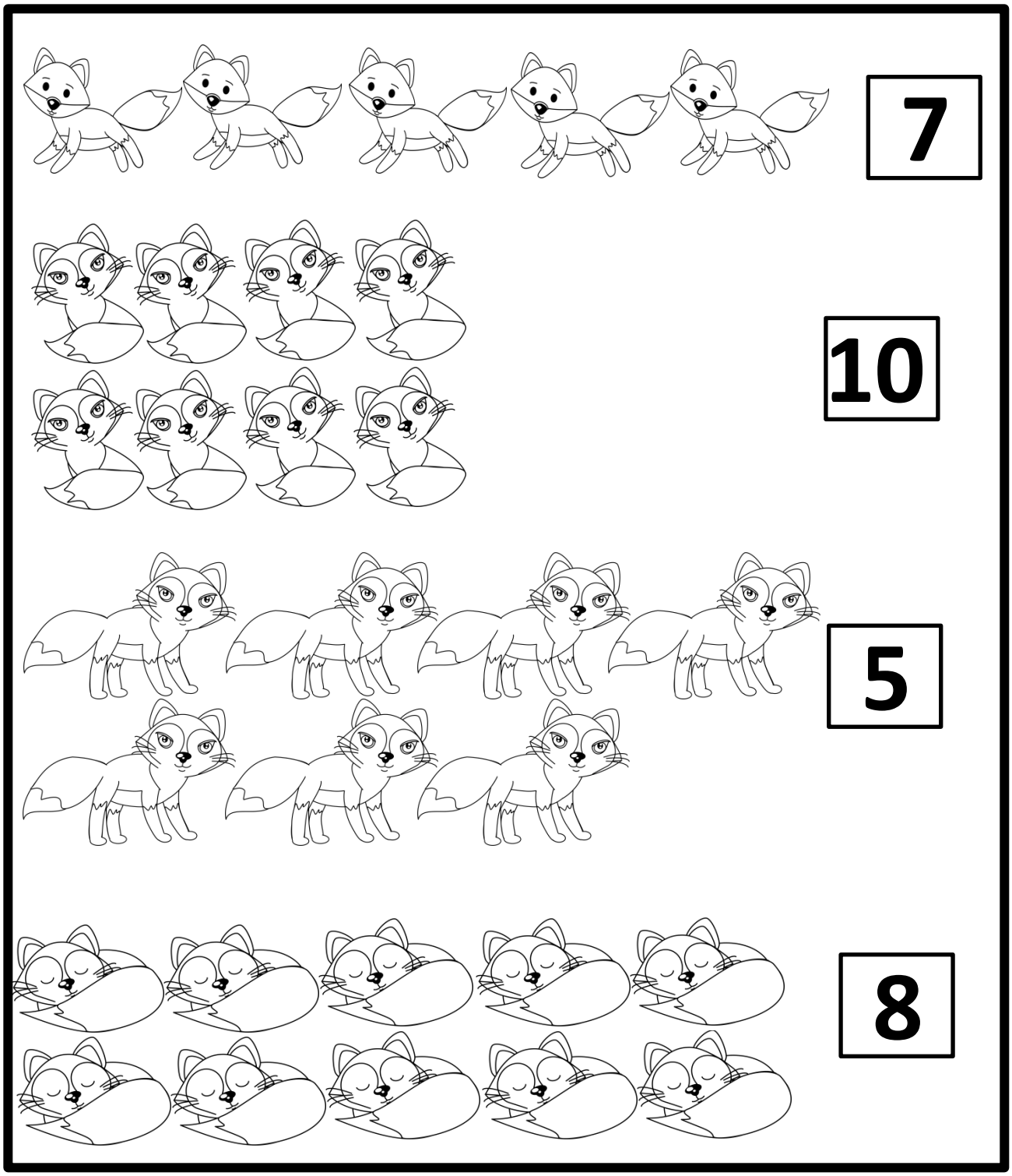

Unește cu o linie mulțimea vulpilor cu numărul corespunzător. Colorează mulțimea cu cele mai multe elemente.

https://teachers-make.com