FIȘĂ DE LUCRU – Matematică

NUME:……

DATA:…….

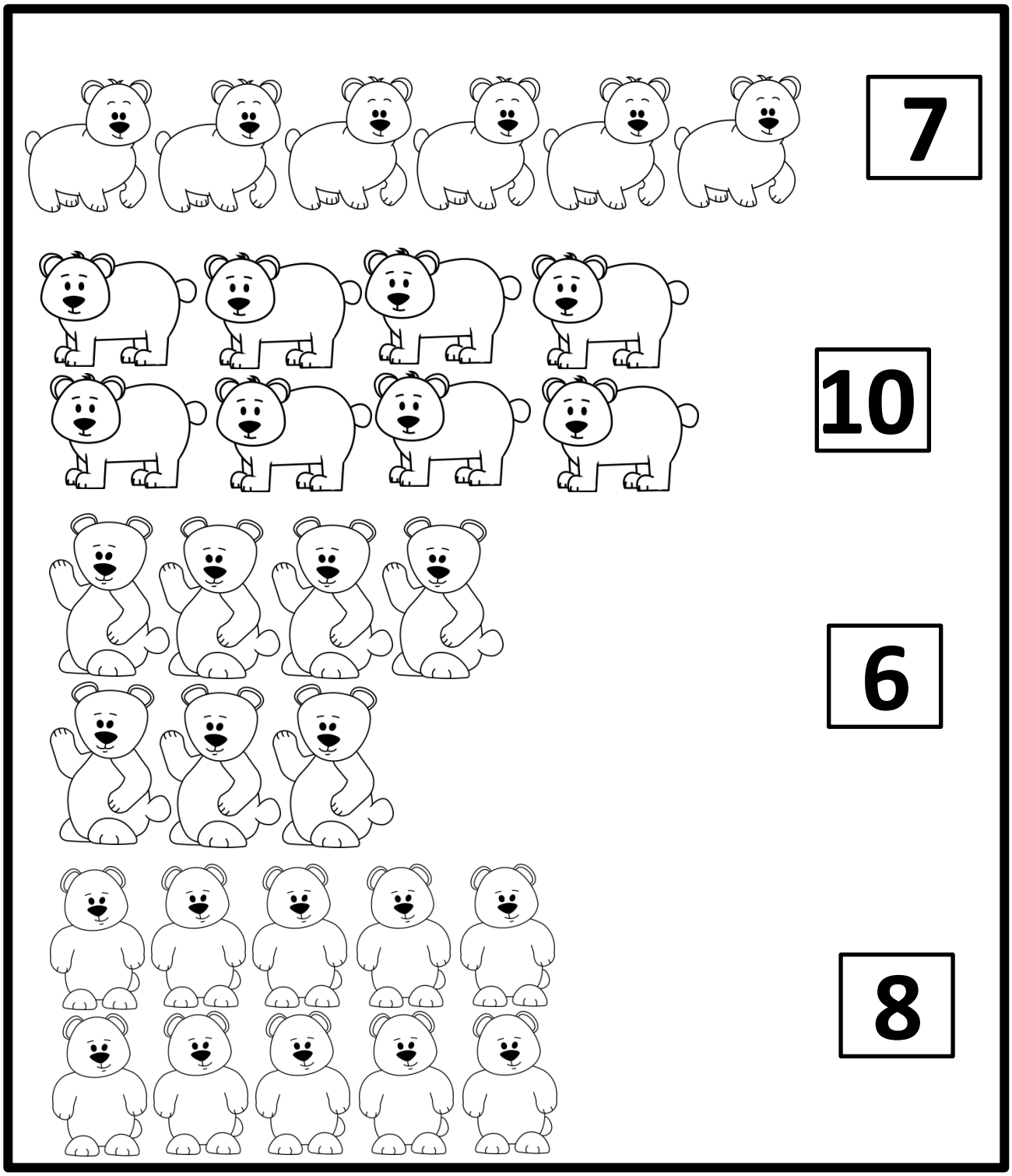

Unește cu o linie mulțimea ursilor cu numărul corespunzător.

Colorează mulțimea cu cele mai multe elemente.