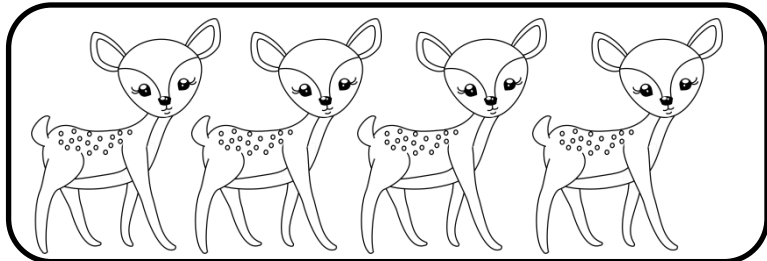


# FIȘĂ DE LUCRU – Matematică


NUME:.....

DATA:.....


Unește cu o linie mulțimea căprioarelor cu numărul corespunzător. Colorează mulțimea cu cele mai multe elemente.




6



3



4



9